Master Maths 8 Worksheet 46
Views on 3 Dimensional Objects 2

46

Name: _____

The front, side and top views of several objects are shown below. Draw these objects on the isometric dot grid.

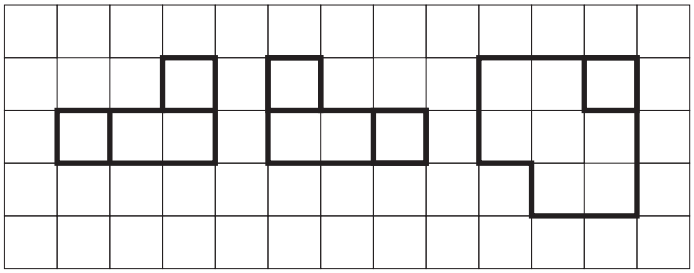

Front View | Side View | Top View

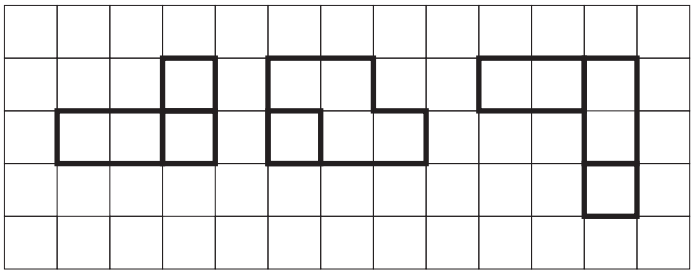

Front View | Side View | Top View

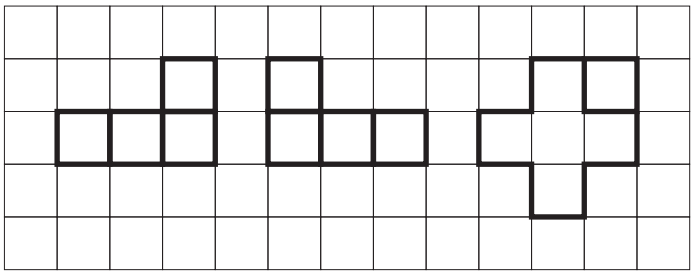

Front View | Side View | Top View

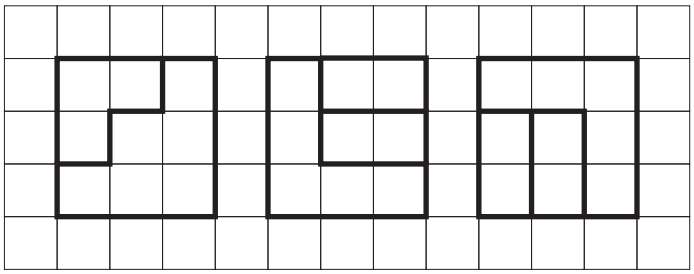

Front View | Side View | Top View

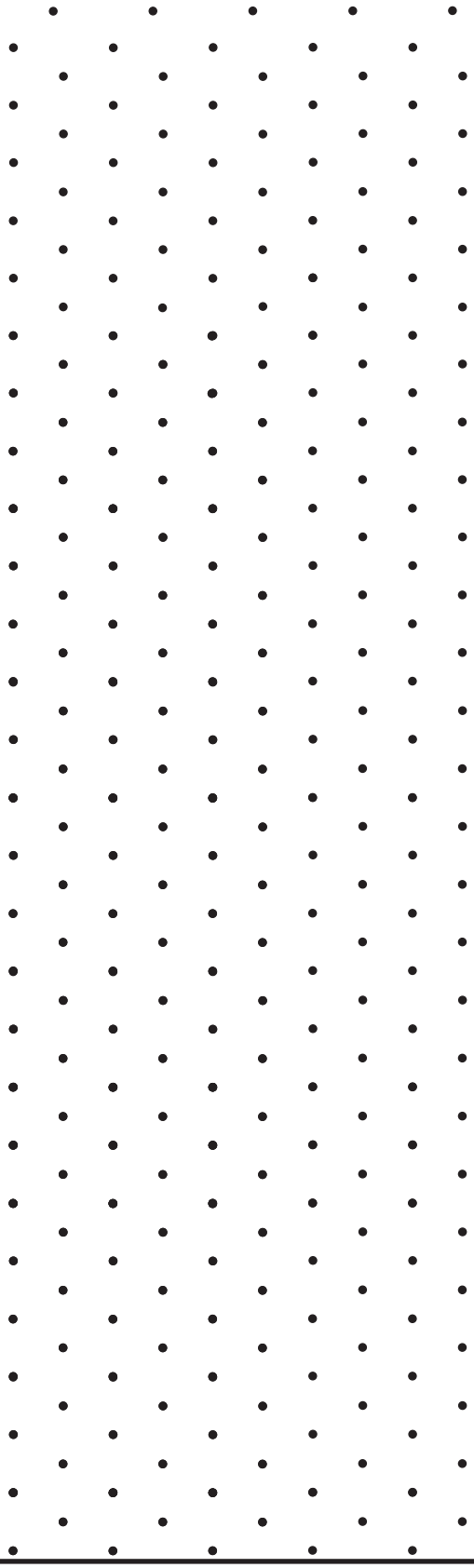

© LEADING EDUCATIONAL RESOURCES